Compass Points

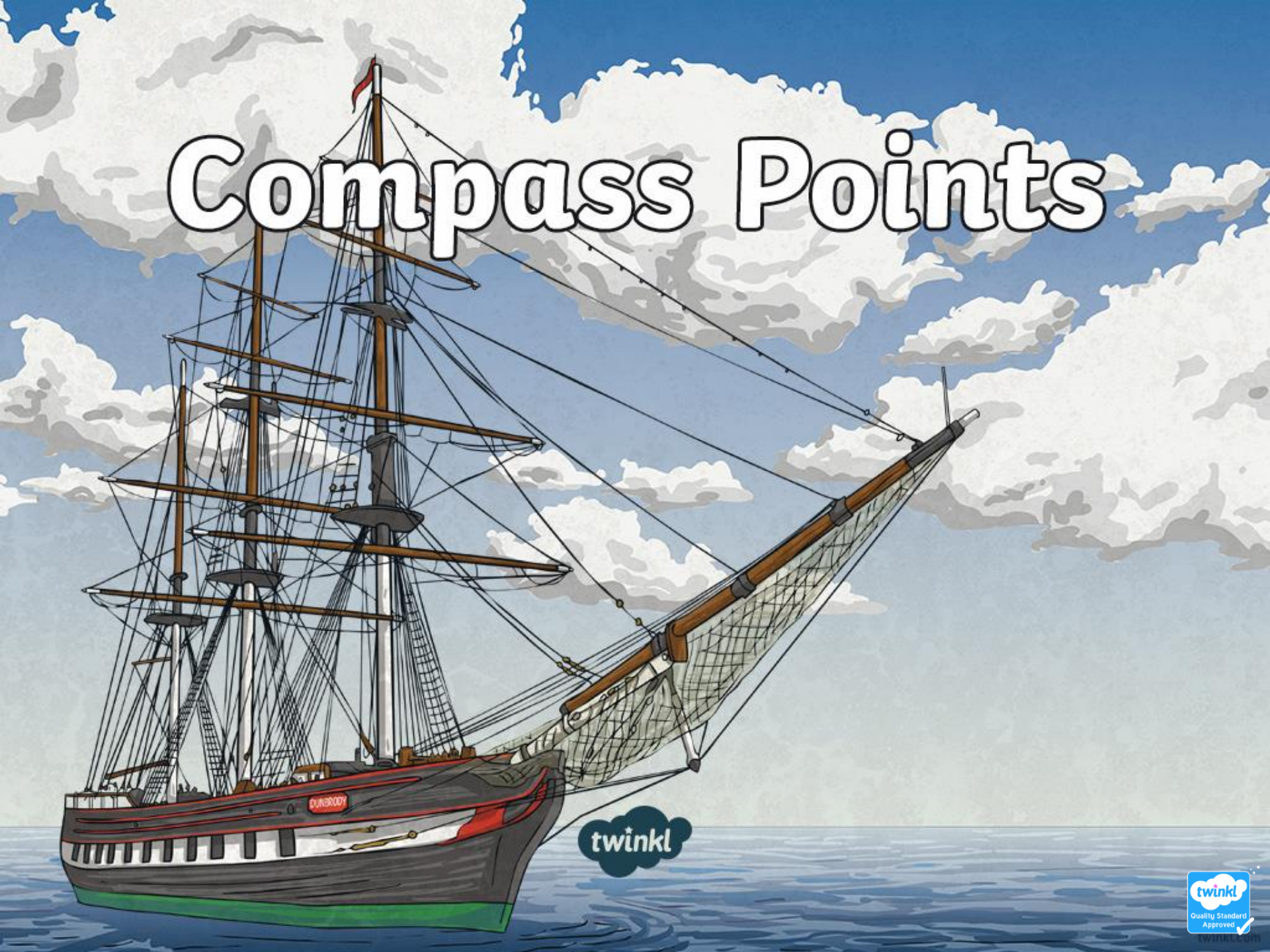

twinkl
twinkl
Quality Standard Approved
twinkl.com

Aim

To recognise and use the points of a compass.

Success Criteria

- I can use the compass points to give directions.
- I can follow directions given using compass points.

twinkl.com

The Four Cardinal Points of a Compass

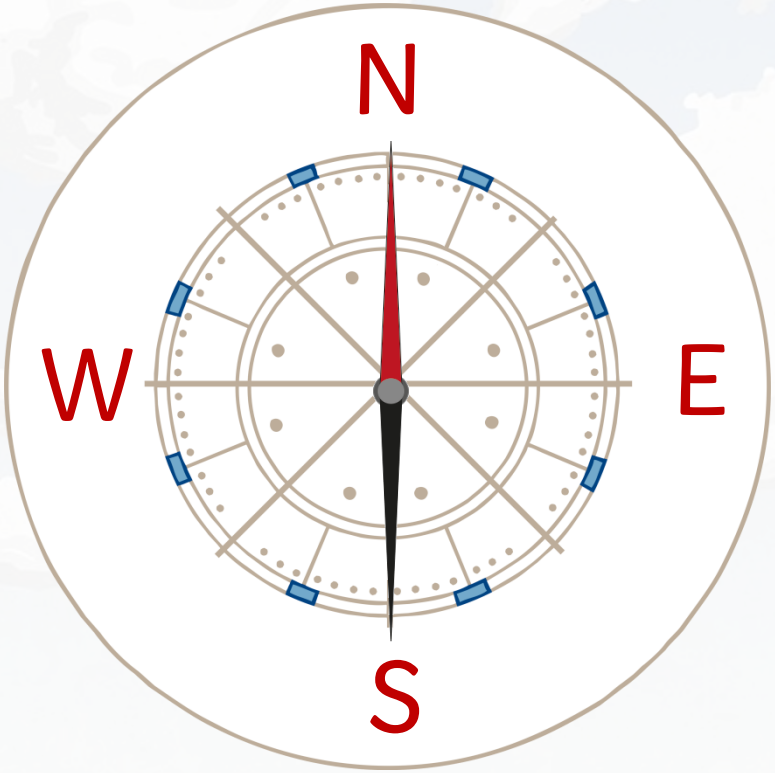

We use compass points to describe position and direction.

There are four main (cardinal) points of the compass:

North, South, East and West.

twinkl.com

Using the Four Cardinal Points

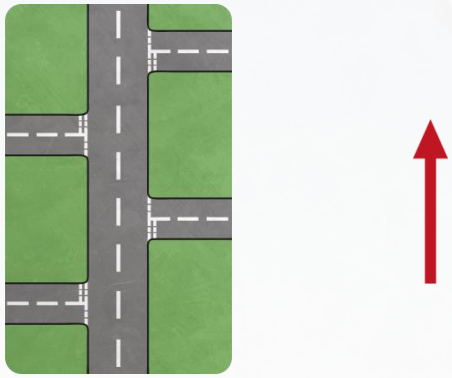

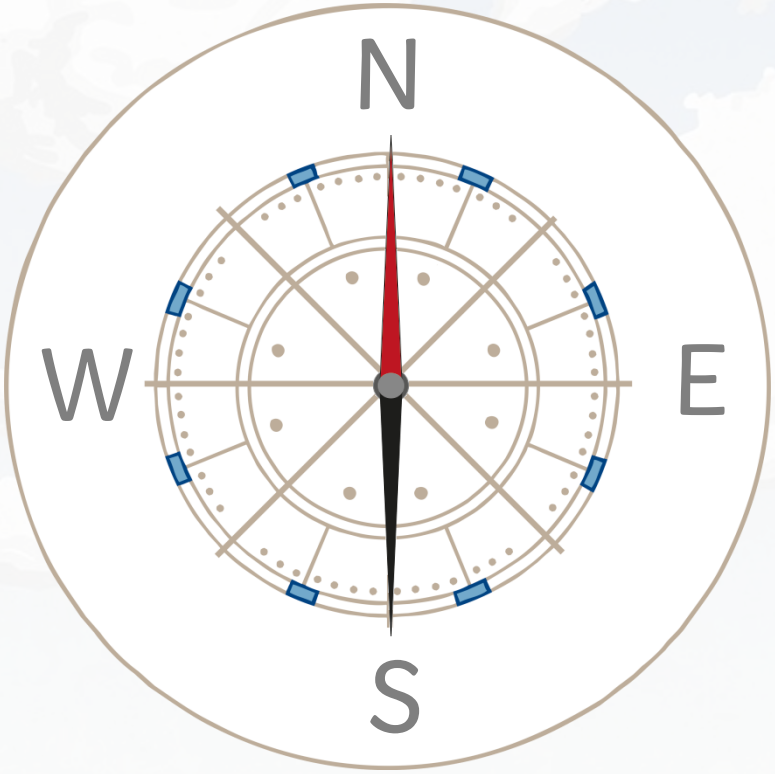

Each quarter turn brings you to a new compass point.

If I am facing North and turn 90° clockwise, I will be facing East.

East

twinkl.com

Using the Four Cardinal Points

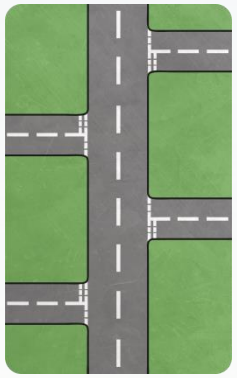

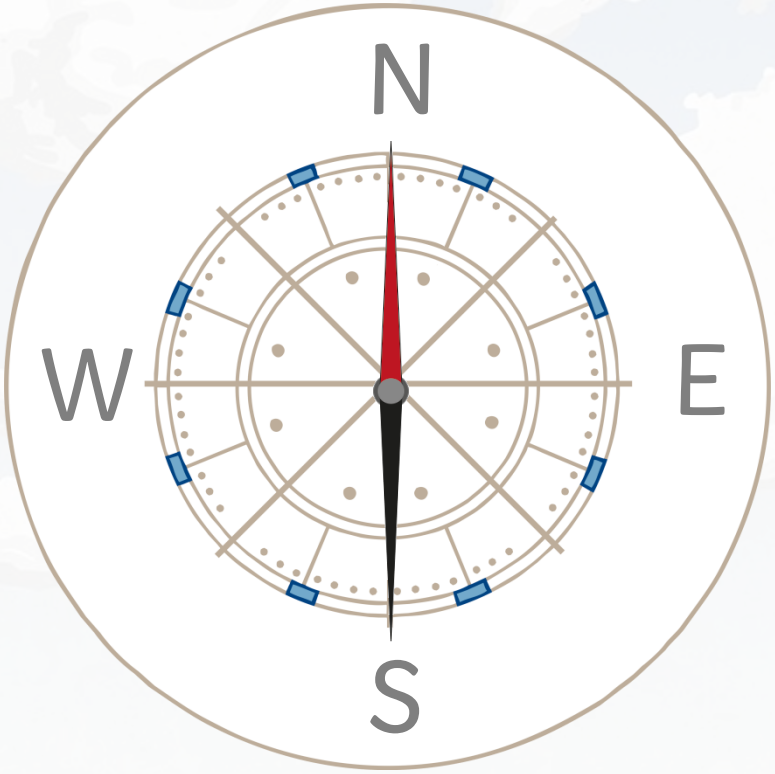

I am facing South and turn 90° **clockwise**.

Which direction am I facing now?

West

twinkl.com

Using the Four Cardinal Points

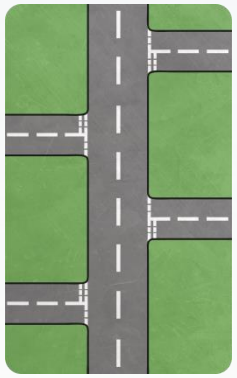

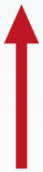

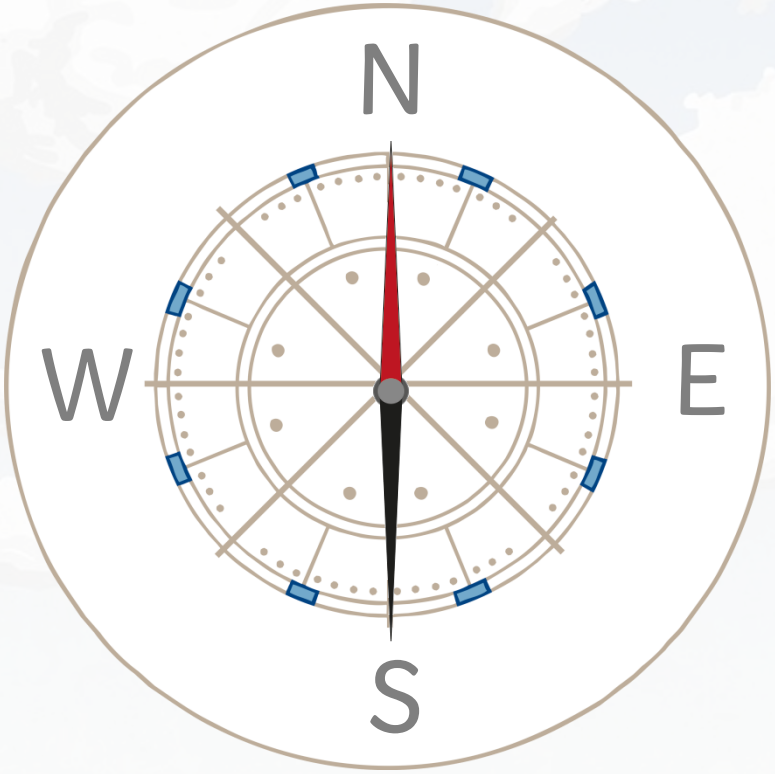

I am facing North and turn 180° **anticlockwise**.

Which direction am I facing now?

South

twinkl.com

Using the Four Cardinal Points

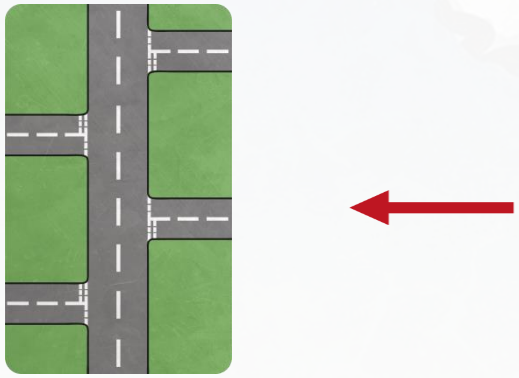

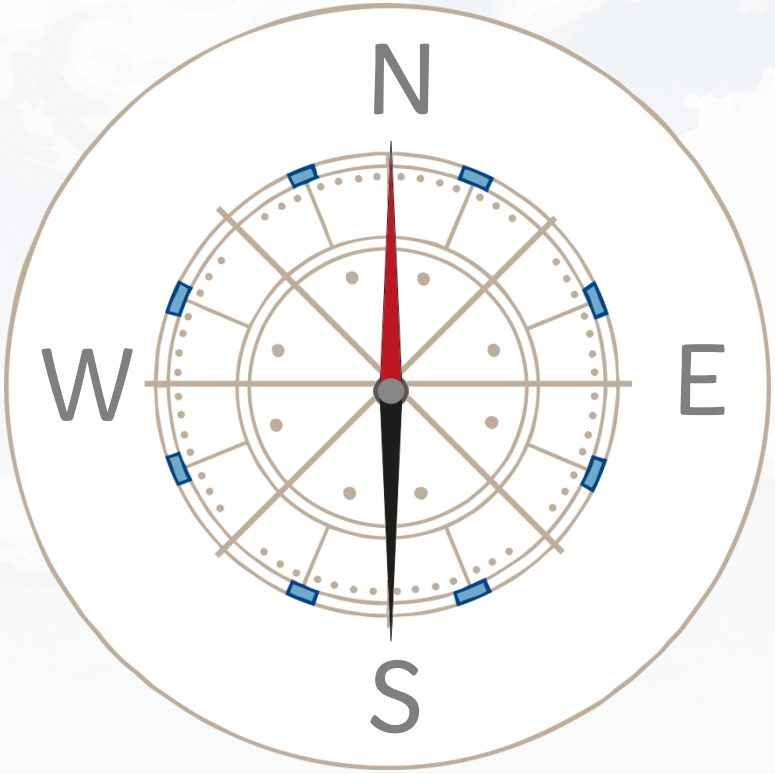

I am facing West and turn 270° **clockwise**.

Which direction am I facing now?

South

twinkl.com

Using the Four Cardinal Points

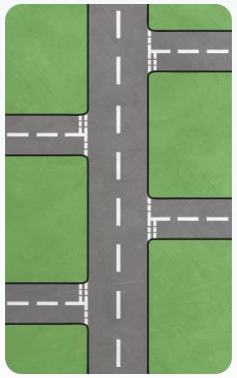

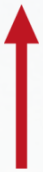

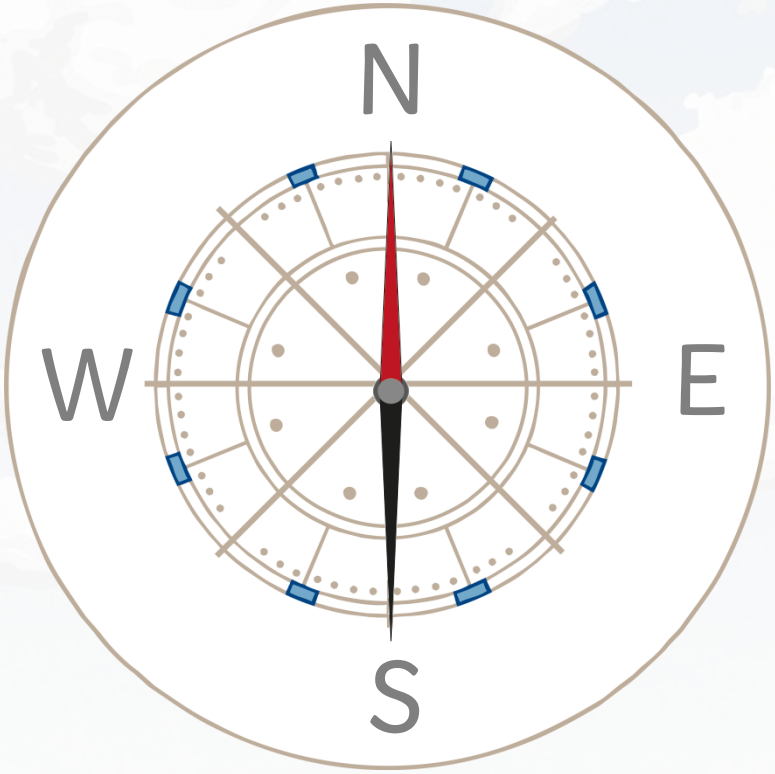

I am facing North and turn 270° **anticlockwise**.

Which direction am I facing now?

East

twinkl.com

The Four Intercardinal Points

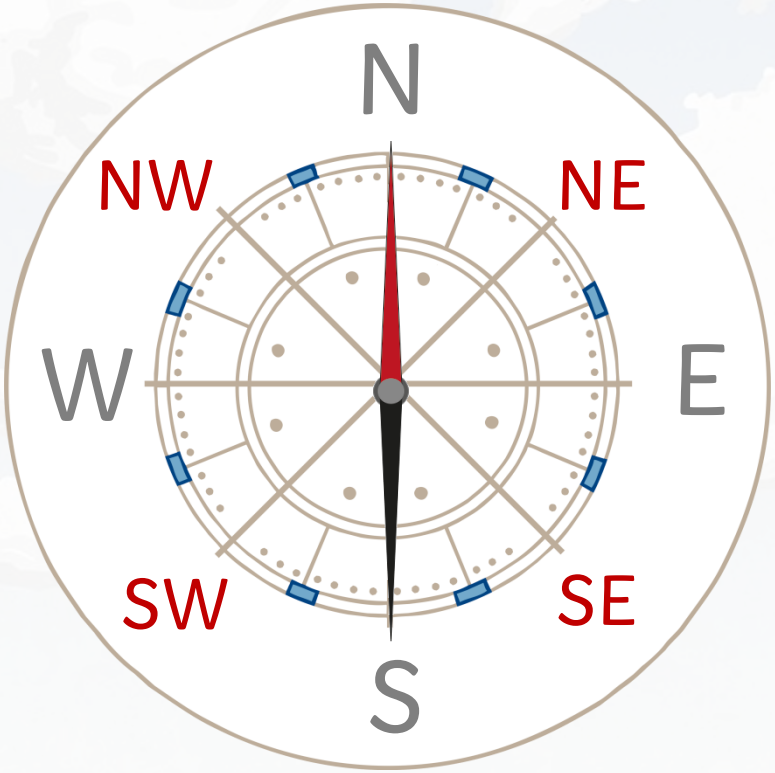

We can be more specific if we use a further 4 (intercardinal) compass points.

These come halfway between the main points and are called:

North-East (**NE**),

South-East (**SE**),

South-West (**SW**)

and North-West (**NW**).

twinkl.com

Using the Four Cardinal Points

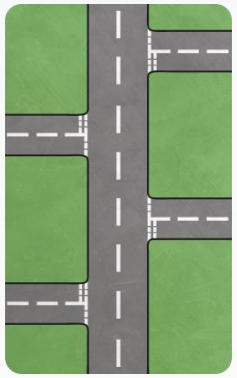

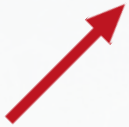

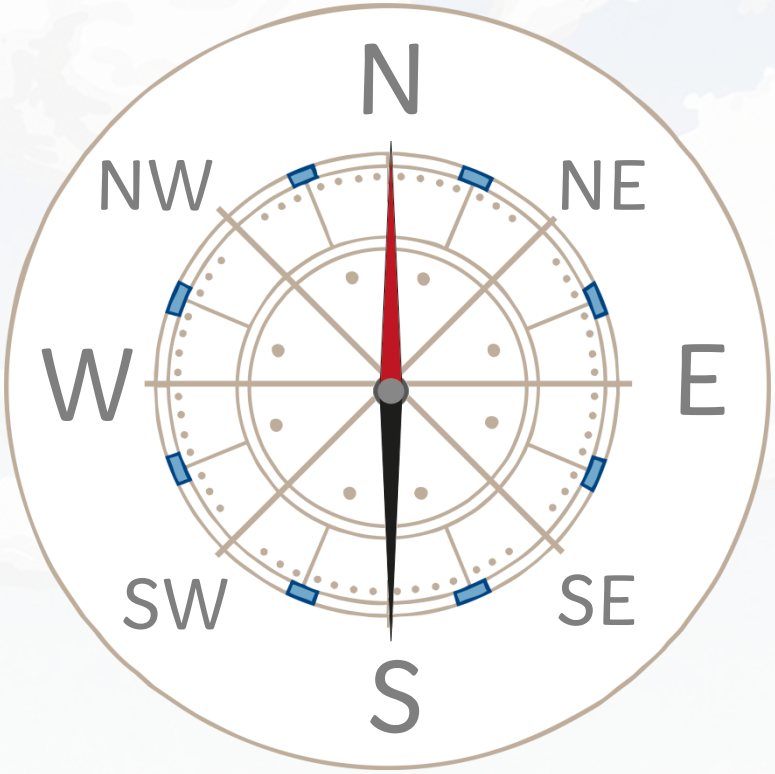

I am facing North-East (NE) and turn 90° **anticlockwise**.

Which direction am I facing now?

North-West

twinkl.com

Using the Four Cardinal Points

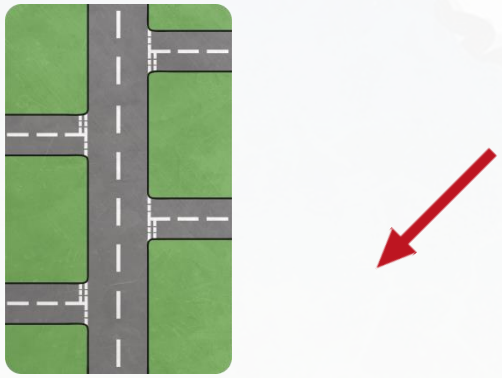

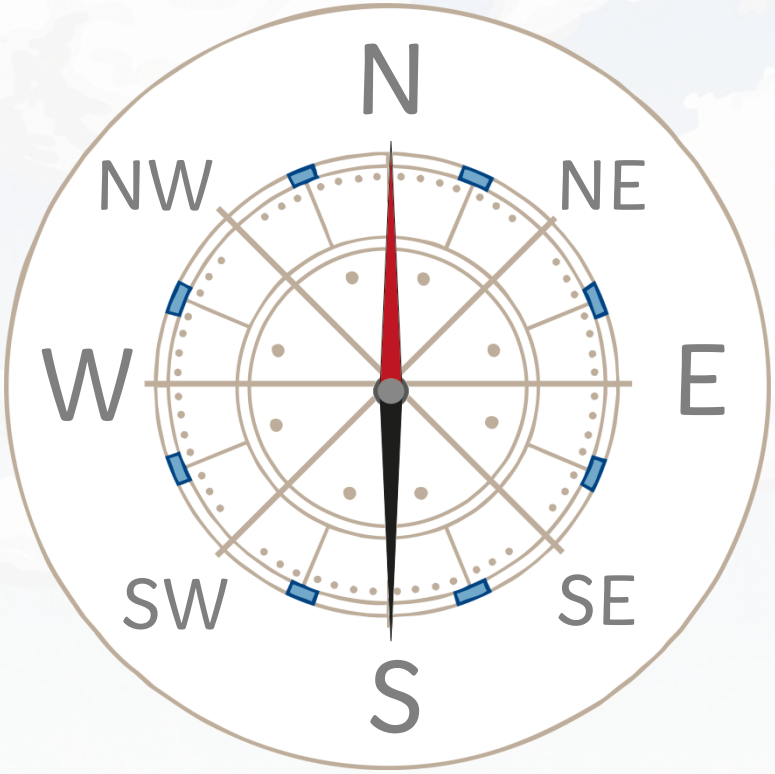

I am facing South-West and turn 180° **clockwise**.

Which direction am I facing now?

North-East

twinkl.com

Using the Four Cardinal Points

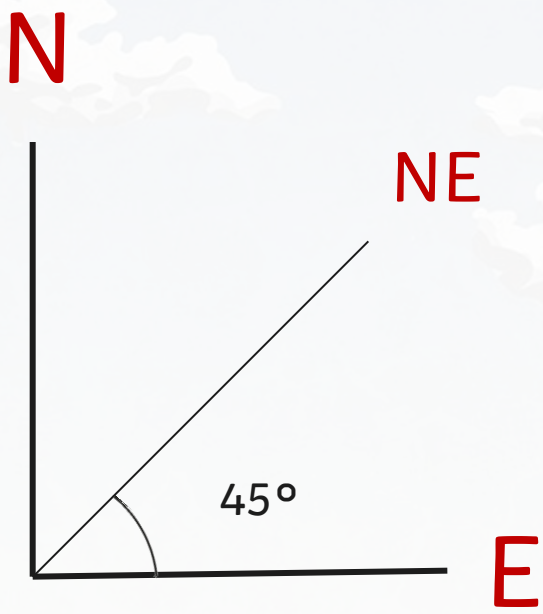

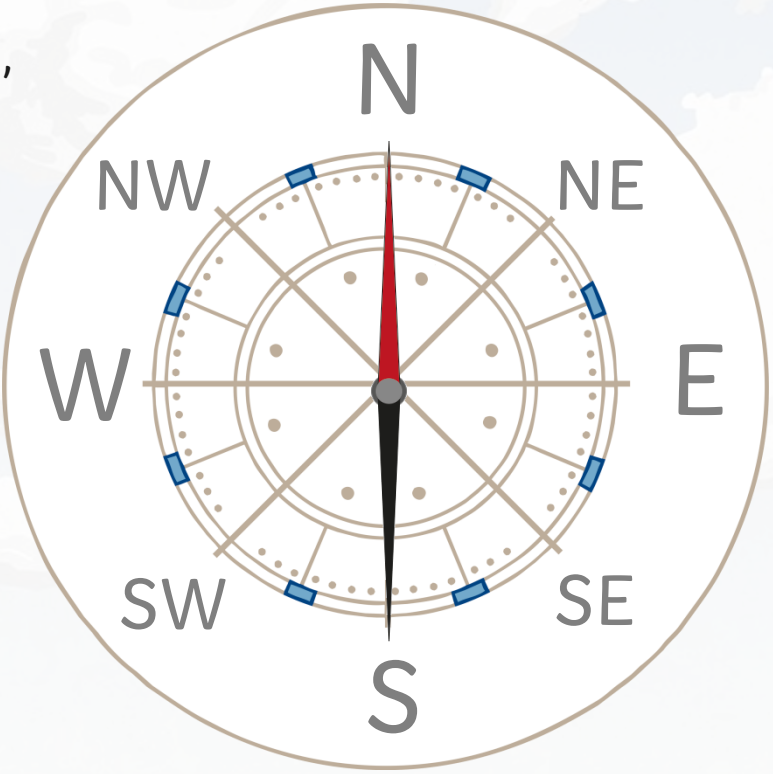

Between each of the 8 compass points, there are 45°. This is $\frac{1}{8}$ of a turn.

twinkl.com

Using the Four Cardinal Points

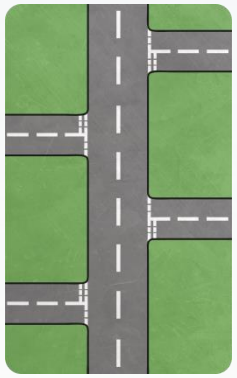

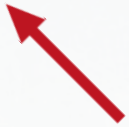

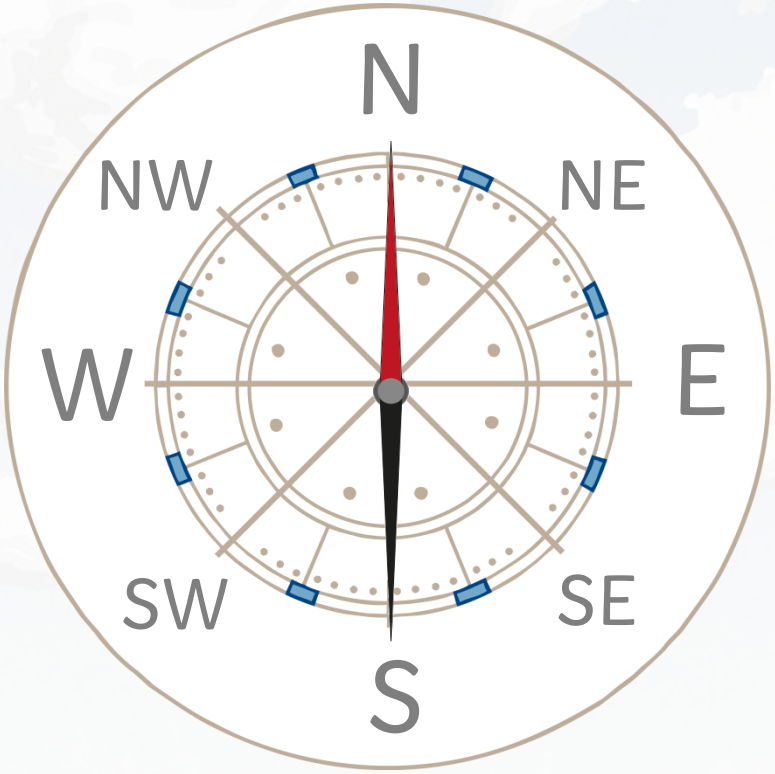

I am facing North-West and turn 45° **clockwise**.

Which direction am I facing now?

North

twinkl.com

Using the Four Cardinal Points

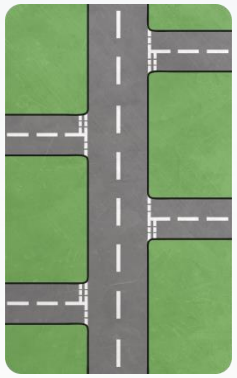

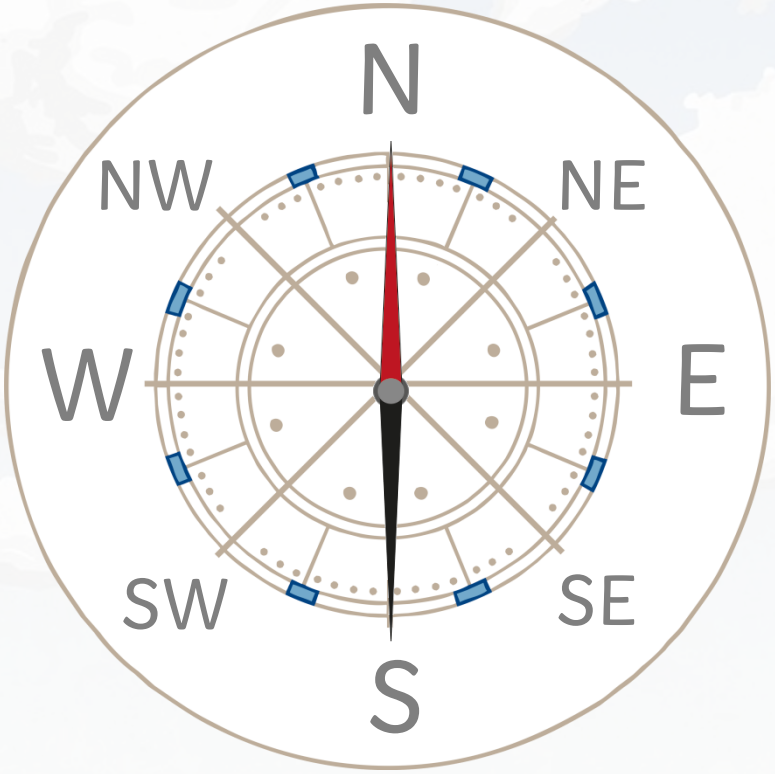

I am facing East and turn 135° **anticlockwise**.

Which direction am I facing now?

North-West

twinkl.com

Where Shall We Go?

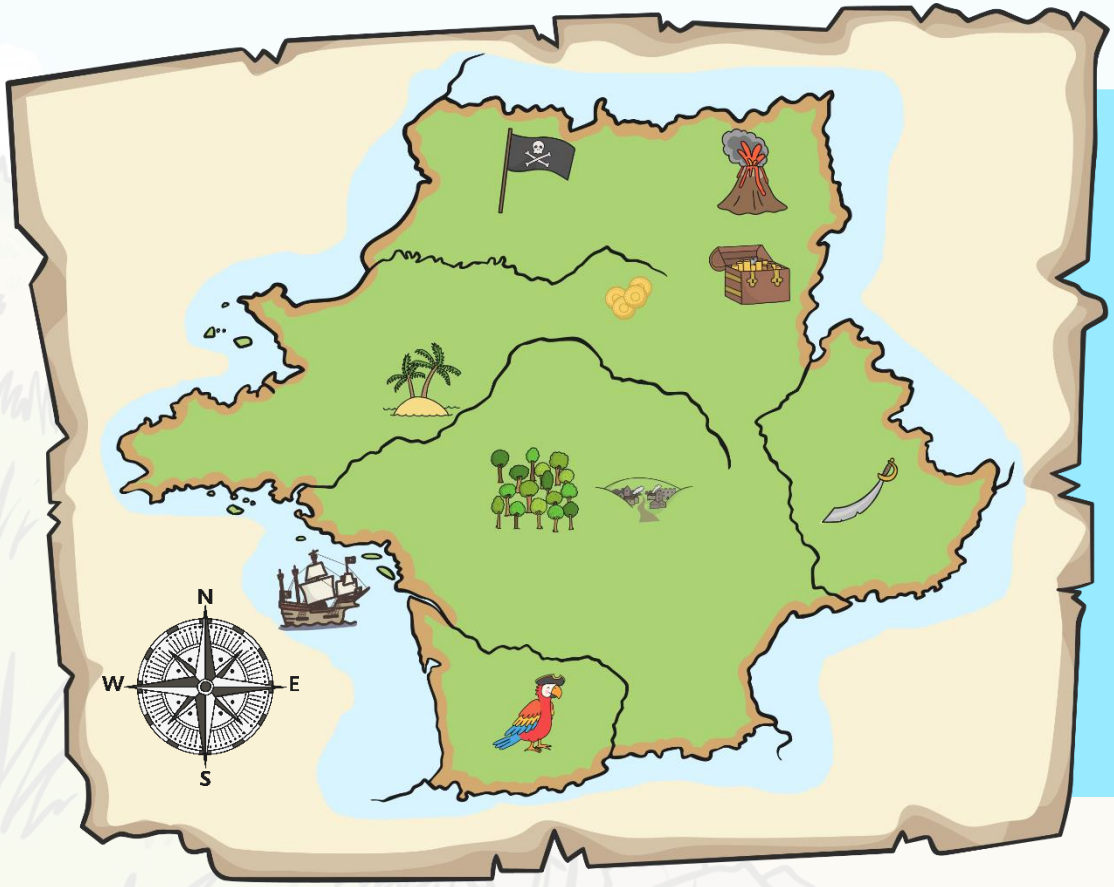

How could you get from the parrot to the flag?

What about from the cutlass to the forest?

How could you get from the palm trees to the treasure?

twinkl.co.uk

Where Shall We Go Now?

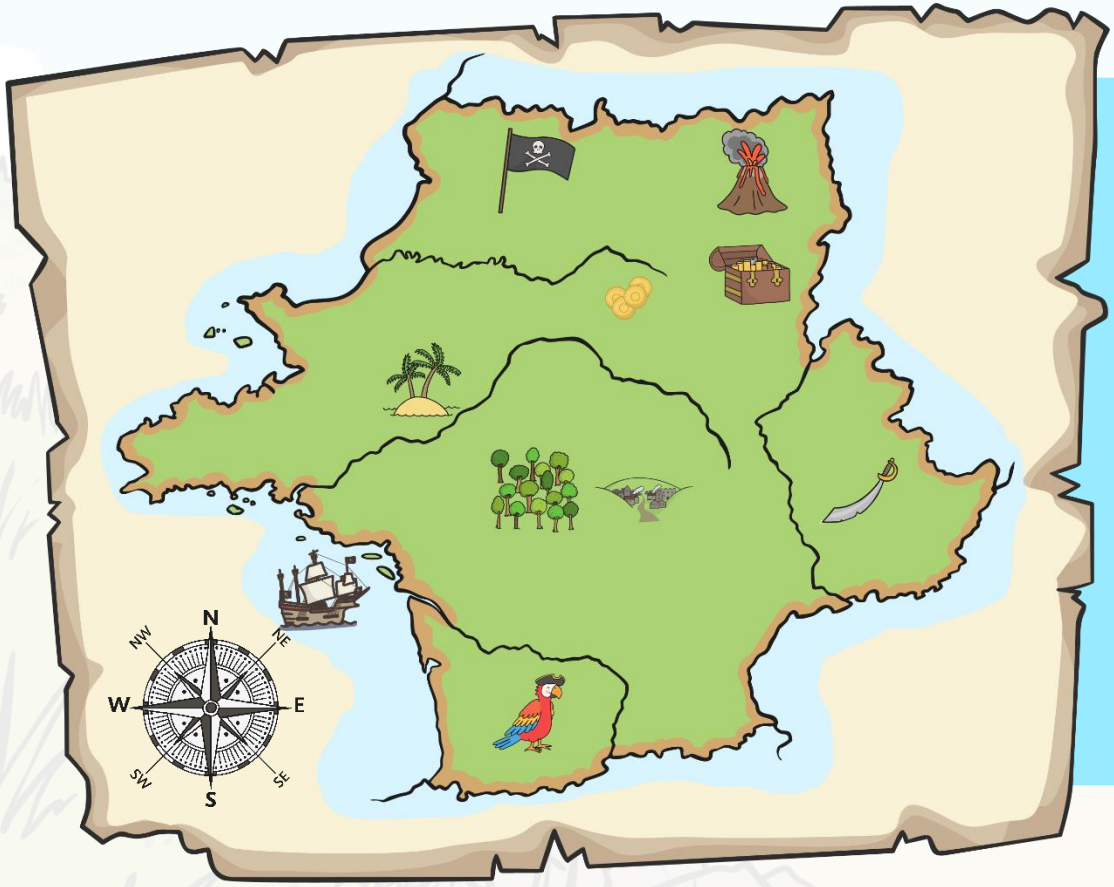

How could you get from the palm trees to the treasure?

How could you get from the coins to the volcano?

How could you get from the forest to the palm trees and then to the flag?

twinkl.co.uk

Giving Directions

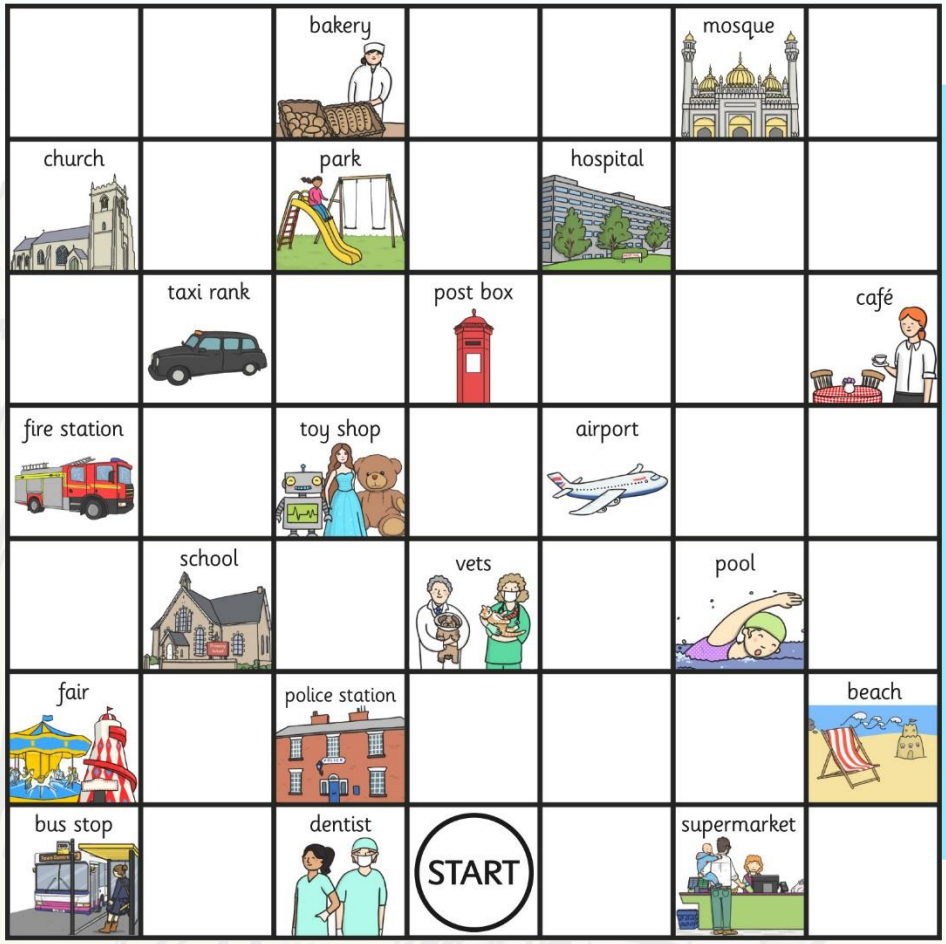

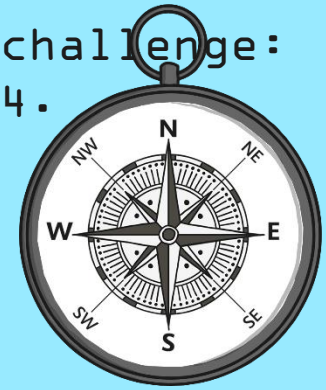

Now it's your turn!

Choose a challenge: 1,2,3 or 4.

Try to give the most direct route.

twinkl.co.uk

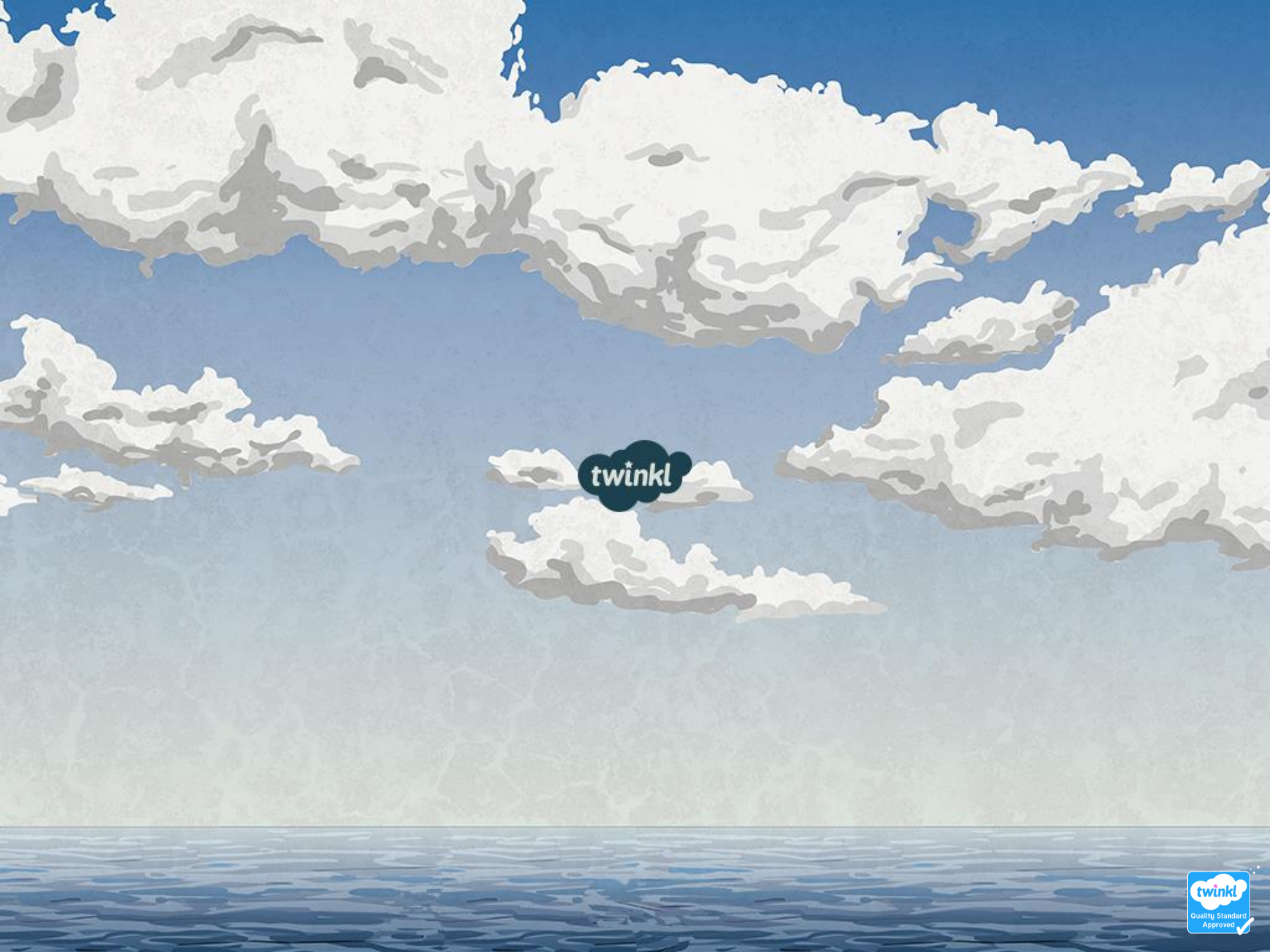
twinkl
twinkl
Quality Standard
Approved