Measure Mass

1. Read the sentences.
   Choose true or false from the drop-down menu.

The car weighs the same as 4 bricks.

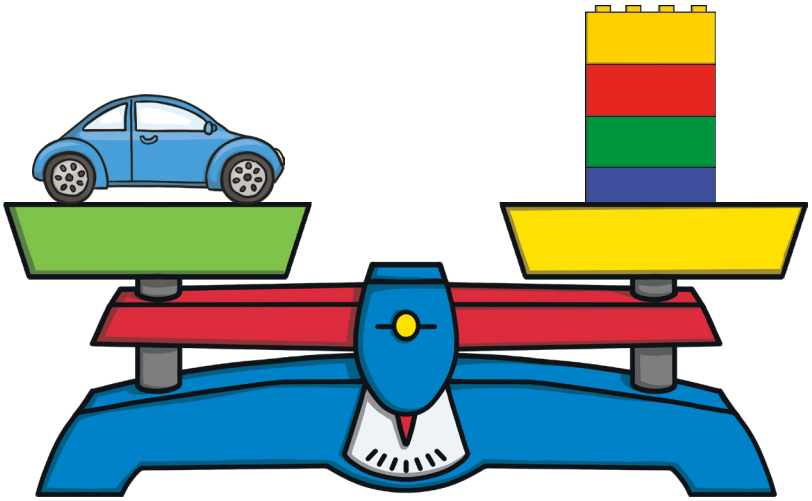

The robot weighs the same as 4 bricks.

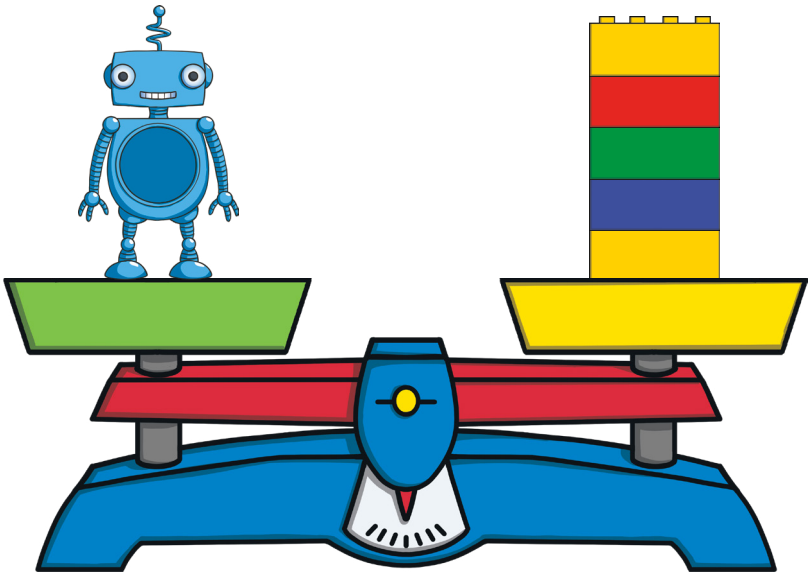

Click Here for Support with using Interactive PDFs

The water bottle weighs the same as 5 bricks.

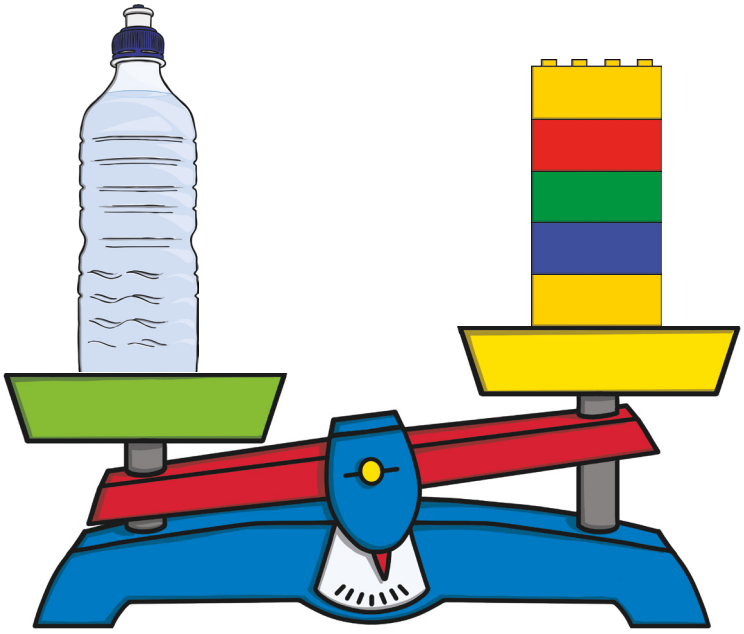

The shoe does not weigh the same as 4 bricks.

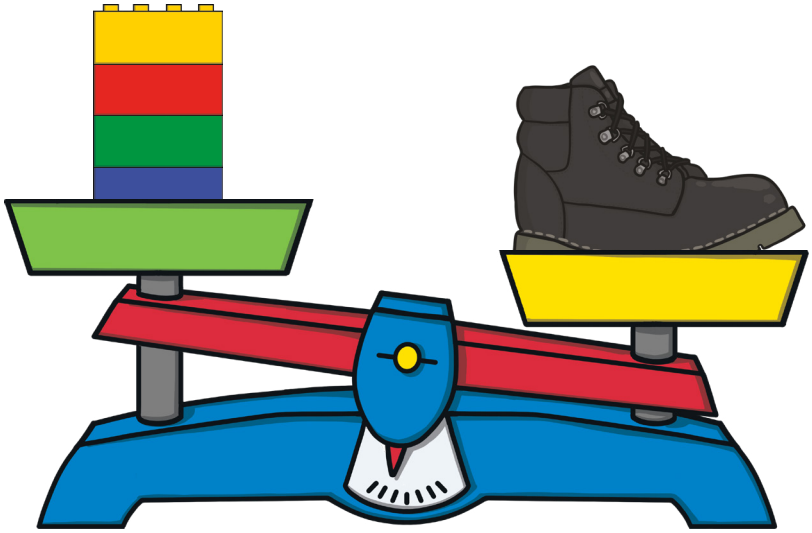

Click Here for Support with using Interactive PDFs

2.

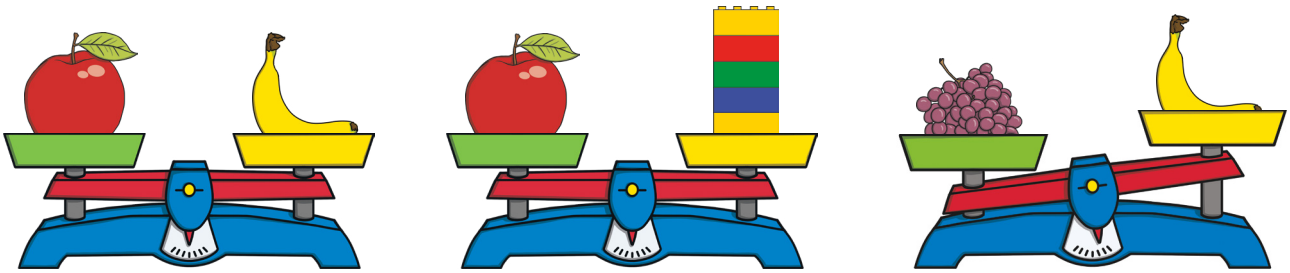

The banana weighs the same as ____ bricks.

Which fruit is the heaviest?

Explain your answer.

How many bricks might the grapes weigh?

Click Here for Support with using Interactive PDFs

3.

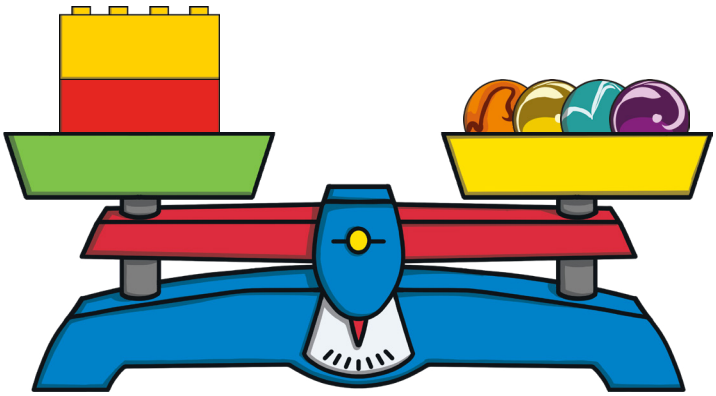

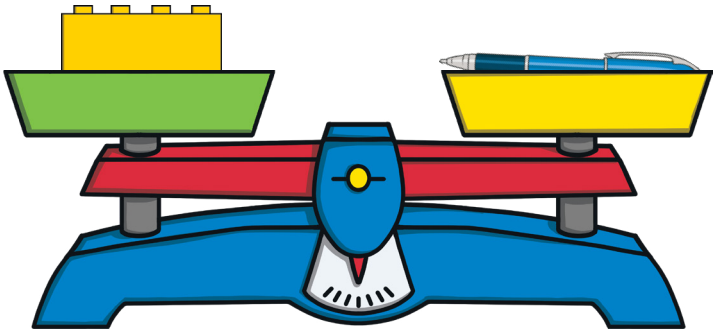

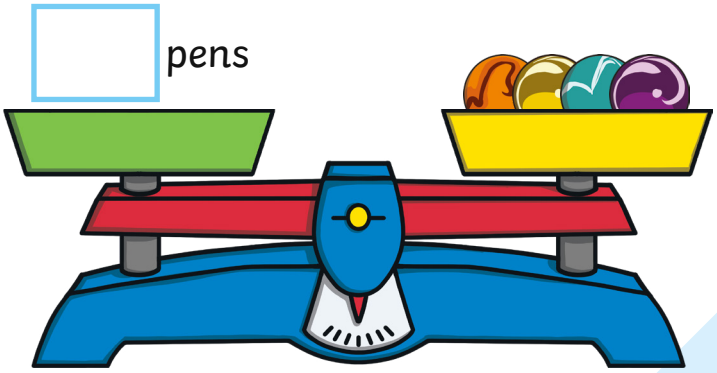

How many pens weigh the same as 4 marbles? Type your answer in the box on the scales.

Click Here for Support with using Interactive PDFs