Wigan LEA Numeracy Centre
Year1
Block 2 Assessment

1

Name:	Date:

Key Objectives Assessed	Part 1	Part 2
Count reliably at least 20 objects	2, 3	12
Read/write/order numbers from 0-20. Understand and use vocabulary of comparing/ordering these numbers	1, 4, 14,	8,9
Understand the operation of + and – and use related vocabulary	5, 10	2, 5
Know by heart all pairs of numbers with a total of 10	9	4
Use mental strategies and appropriate operations to solve simple problems	12,14,15	3, 6
Say the number that is 1/10 more/less than any given number to 30	13	11
Compare/measure lengths using direct comparisons or suitable standard/non standard units. Record and estimate	6	
Use everyday language to describe features of familiar 3D shapes	7, 8	
Count on/back in 1's from any small number and in 10's from and back to 0		7
Other Objectives Assessed		
Begin to count in steps of 5 from 0-20 or more and back again	11	
Work out how to pay an exact sum using smaller coins		14
Begin to count in steps of 3 from zero		13
Understand and use vocabulary related to time		1, 10
Solve problems by sorting/classifying/organising information using a simple table		15

MARK	LEVEL

Year 1 Block Assessment 2 (part 1)

1. **Write the missing numbers**

1	2	3	4				8	9	10

(1)

2.

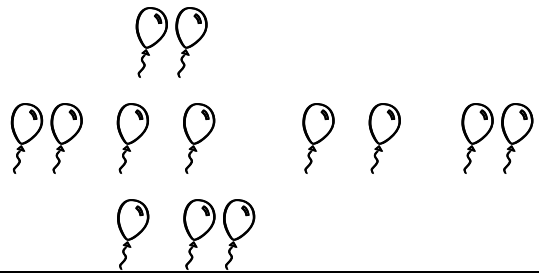

How many balloons?

(1)

3.

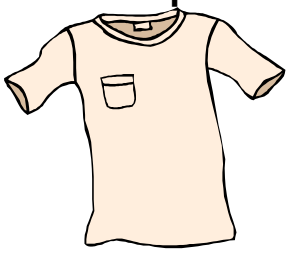

Draw 8 spots on the shirt.

(1)

4. **An apple weighs 8 cubes. A pear weighs 9 cubes. Which is heavier?**

(1)

5. **An costs 5p**

How much will 2 cost ? p

(1)

6.	Draw a crayon that is <u>shorter</u> than this one 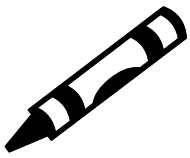 Draw a snake <u>thicker</u> than this one 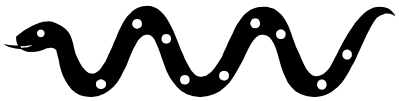	(2)
7.	Tick (✓) the shapes with only straight edges 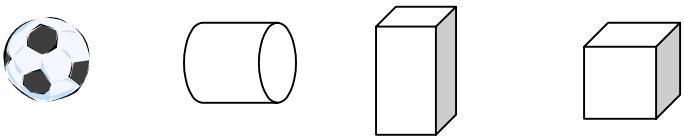	(2)
8.	Match these shapes to their names. 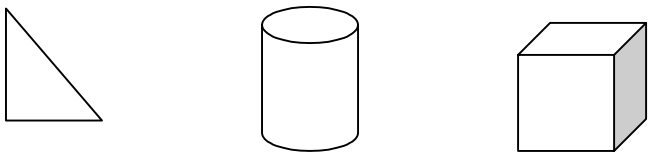 Cylinder cube triangle	(2)
9.	10 – ☐ = 2 8 + ☐ = 10	(2)

10.	What is the total of ? **6 + 2 + 4** ☐	(1)

11.	Continue the pattern….. 10 | 15 | ☐ | 25 | 30 | ☐ | ☐ | 45	(2)

12.	You have 18p. You spend 7p. How much is left? ☐ p	(1)

13.	10 more than 15 is ☐ 1 less than 23 is ☐	(2)

14.	An elephant weighs 12 bricks. A mouse weighs 3 bricks. What is the difference between their weights? 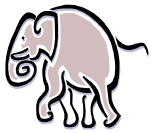 12 brick 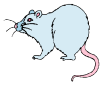 3 bricks ☐ bricks	(1)

15.	I have 24 bananas. I sell 8 of them. How many are left? ☐	(1)

Year 1 Block Assessment 2 (part 2)

1.	What day comes after Wednesday? Put a ✓ in the box Sunday ☐ Tuesday ☐ Thursday ☐	(1)
2.	I have 8 sweets. I give 4 away. How many are left? ☐ sweets	(1)
3.	A girl has 3 books. Her friend gives her 5 more. How many books does she have altogether? ☐ books	(1)
4.	△ + □ = 10	(1)
5.	10 add 9 add 1 = ☐	(1)
6.	I have 10 cakes in my box. I eat 4 of them. How many are left? ☐ cakes	(1)
7.	Begin at 7 and count on 9. What number do you land on? 5 6 7 8 9 10 11 12 13 14 15 16 17 18 ☐	(1)

8.	**Put these numbers in order in the boxes. Start with the smallest.** **18 14 7 11 15** **smallest** ☐ ☐ ☐ ☐ ☐	**(1)**
9.	**Begin at 1. Count in 2's. Write the missing numbers** **1 3 5** ☐ ☐ **11** ☐	**(2)**
10.	**Look at the clock.** 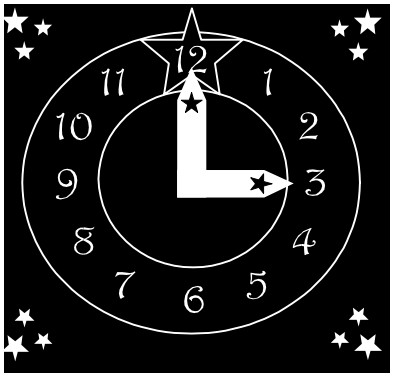 **What time is it?** ☐ **o'clock** **What time will it say in 2 hours?** ☐ o'clock	**(2)**
11.	**If I add 10 to my number the answer is 27.** ☐ **What is my number?**	**(1)**

12. **Count how many**

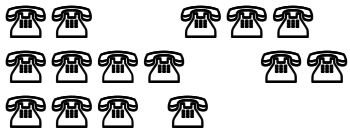

☐

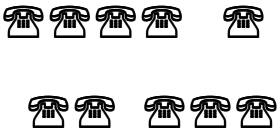

☐

(2)

13. **Fill in the missing numbers in the pattern**

0 3 6 ☐ ☐ 15 18

(1)

14.

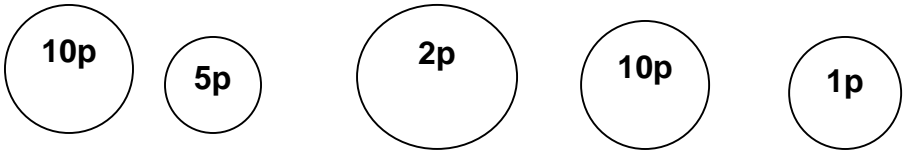

Colour the coins to pay for a lolly costing 23p

(1)

15.

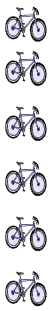

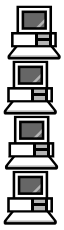

Finish the Chart

Our favourite toy

bike **computer** **skateboard** **yo-yo**

6 children like their bike
4 children like their computer
2 people like their skateboard
8 people like their yo-yo

(1)