Name Date

COUNTING OBJECTS TO 30 SHEET 2A

Draw rings around groups of ten objects to help you count them.

1) 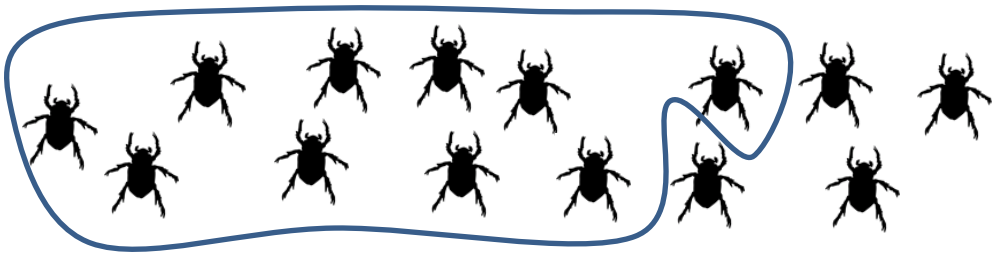

How many?

2) 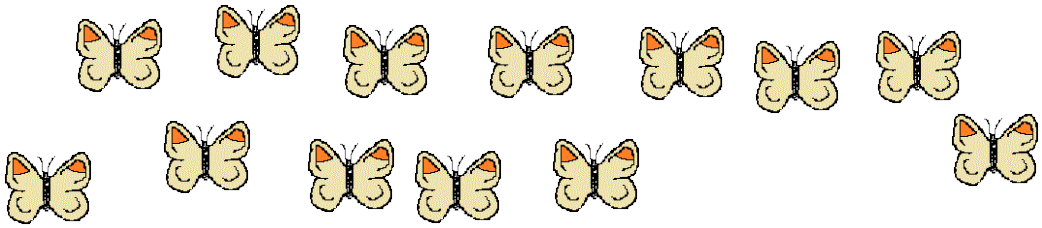

How many?

3) 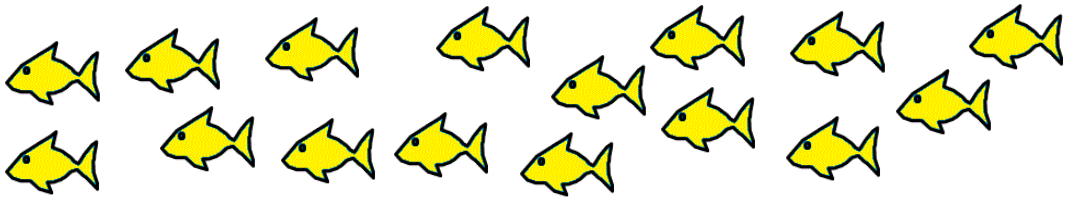

How many?

4) 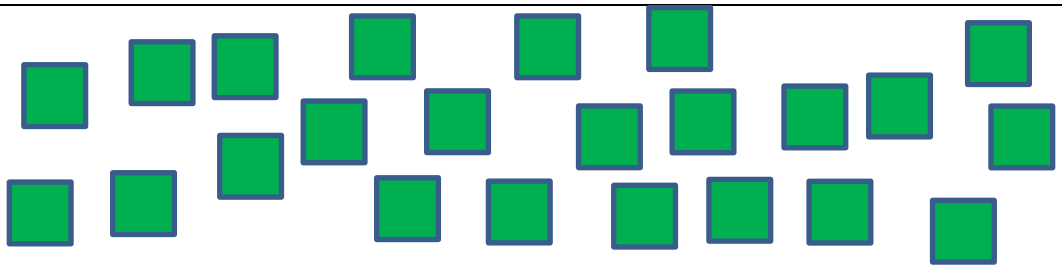

How many?

5) 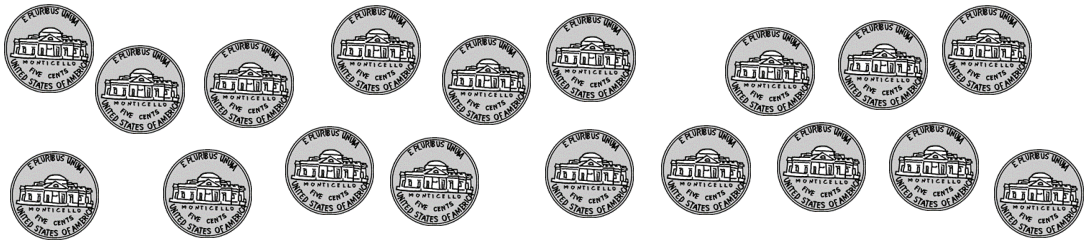

How many?

6) 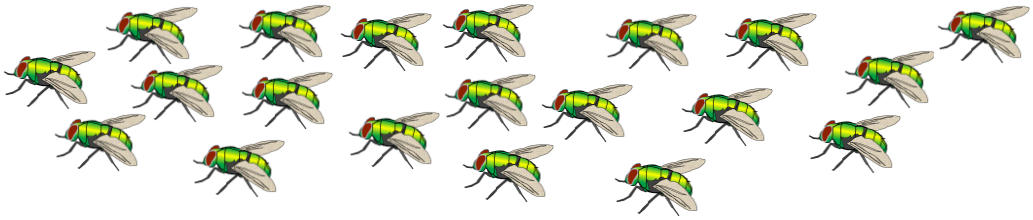

How many?

Free Math sheets, Math games and Math help
MATH-SALAMANDERS.COM

Name Date

COUNTING OBJECTS TO 30 SHEET 2A ANSWERS

1)

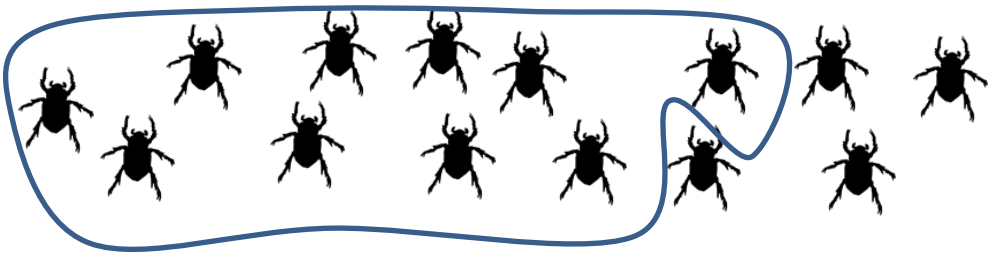

How many?

14

2)

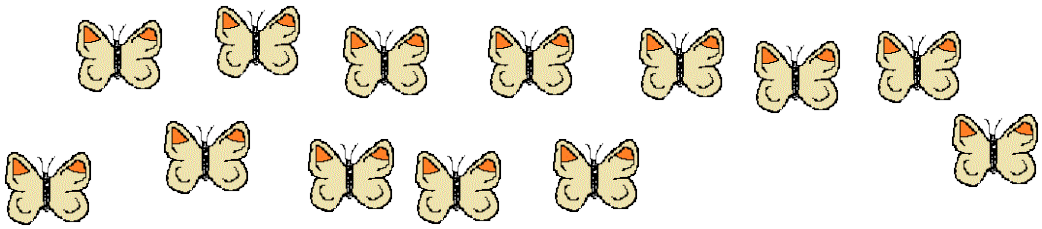

How many?

13

3)

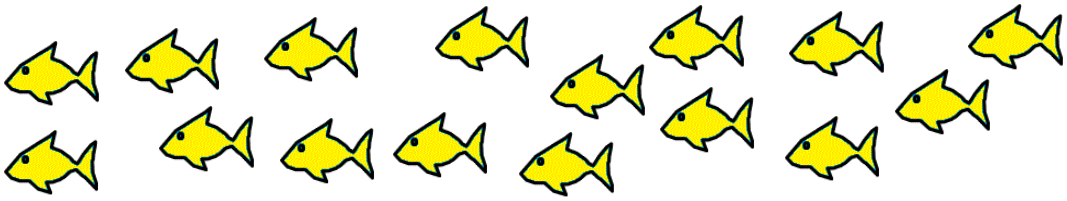

How many?

16

4)

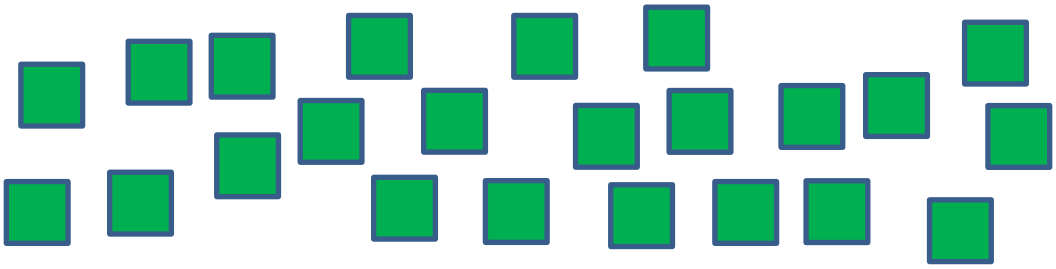

How many?

23

5)

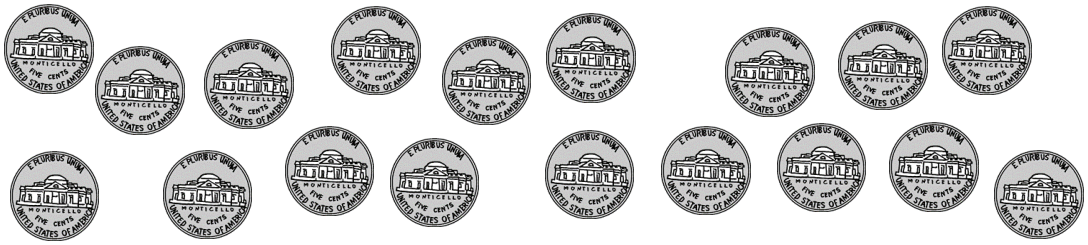

How many?

18

6)

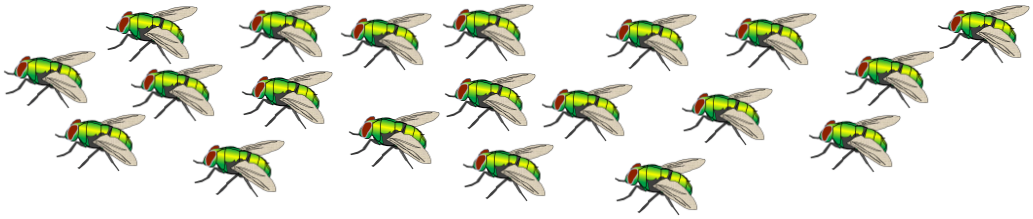

How many?

20

Free Math sheets, Math games and Math help
MATH-SALAMANDERS.COM

Name Date